Halving Numbers

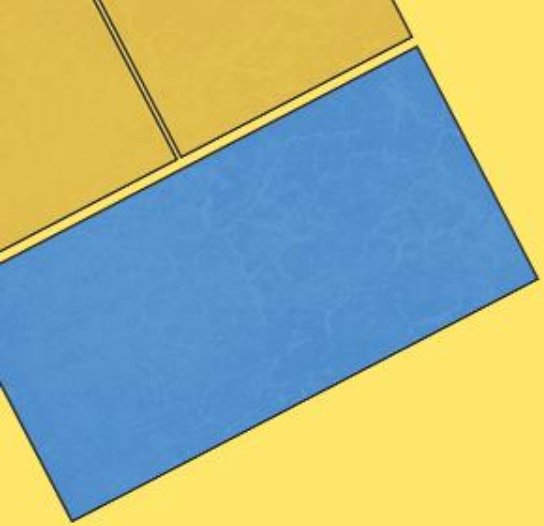

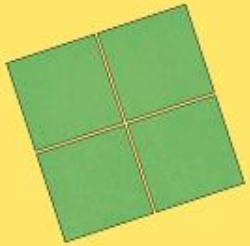

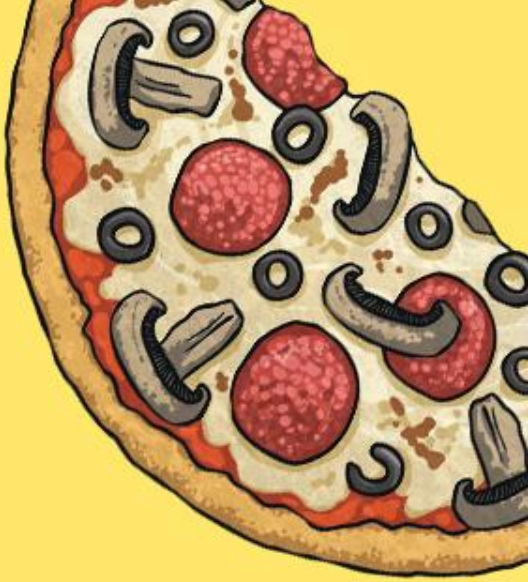

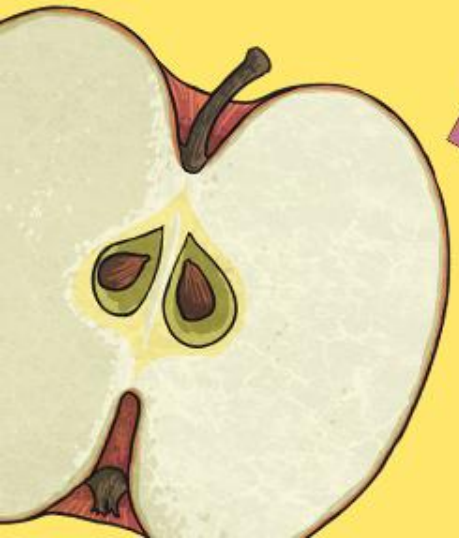

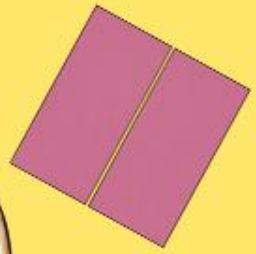

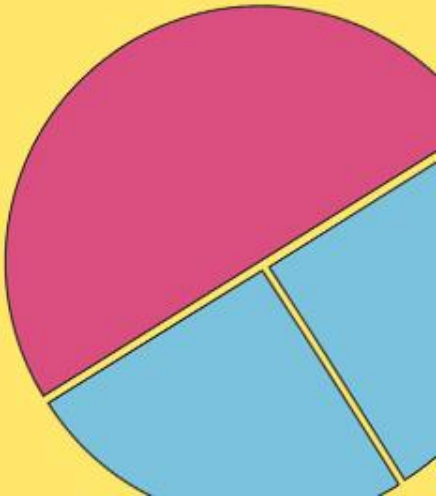

twinkl

Important Words

number

1 2 3 4 5 6 7 8 9 10

1 2 3 4 5 6 7 8 9 10

half

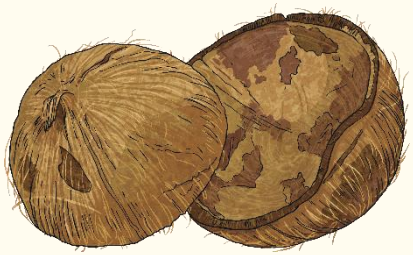

into 2 groups of same amount or size

equal

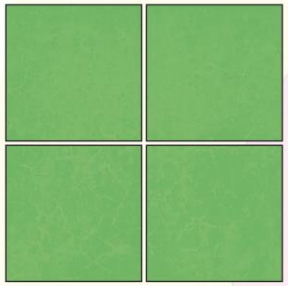

The same in amount or size

twinkl.com

What Are We Learning?

Challenge Steps

find half of numbers up to 4

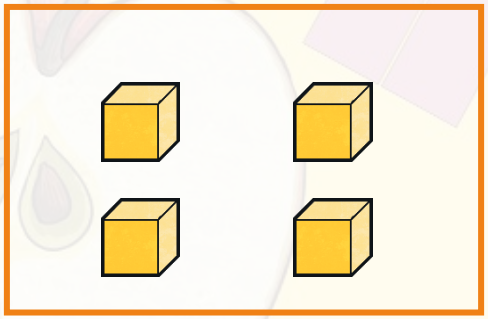

find half of numbers up to 10

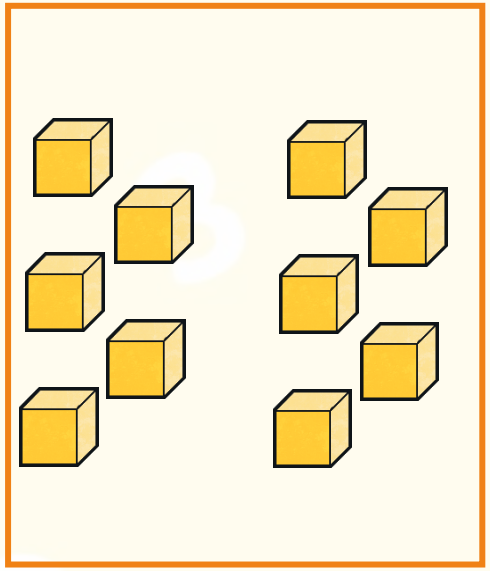

find half of numbers up to 20

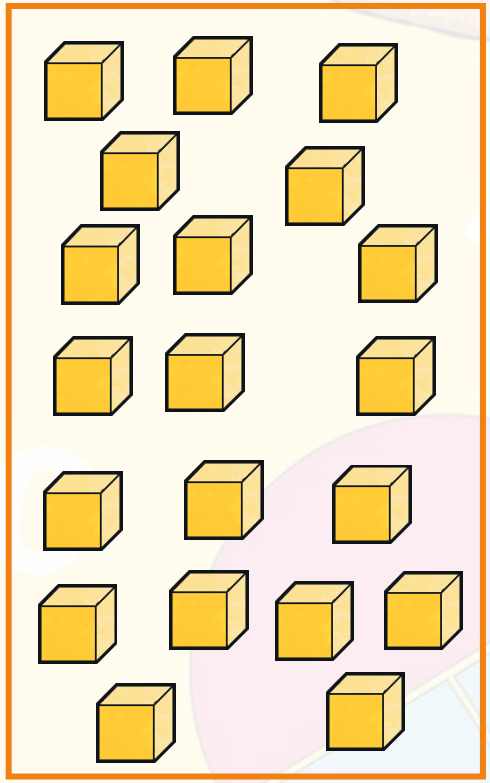

twinkl.com

How Can We Share the Strawberries between the 2 Boys?

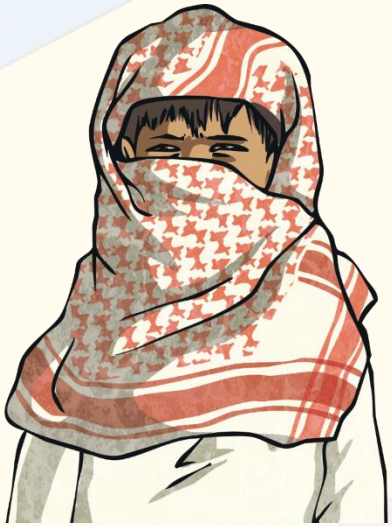

Abdulla

We need to have the same

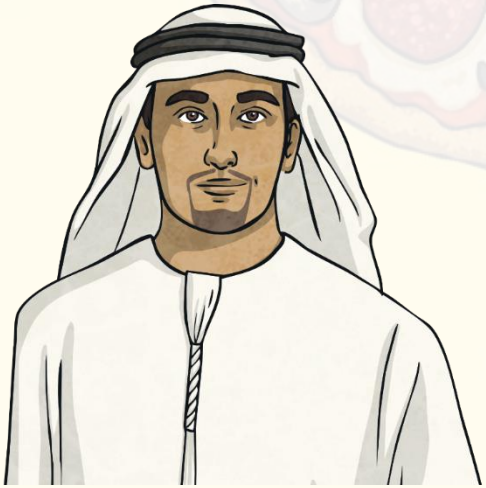

Saif

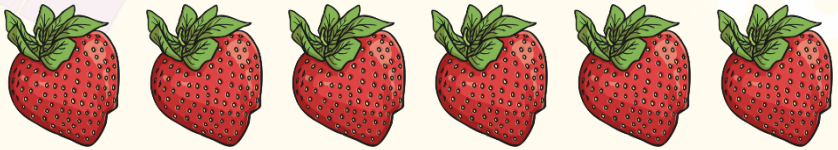

twinkl.com

Can You Share the Arabian Leopards Equally between 2 Mountains?

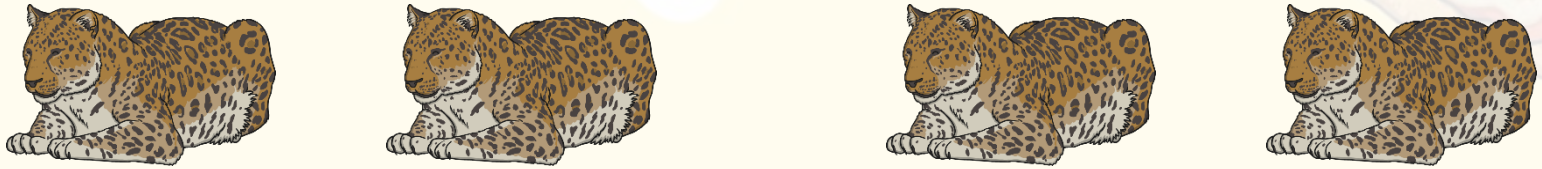

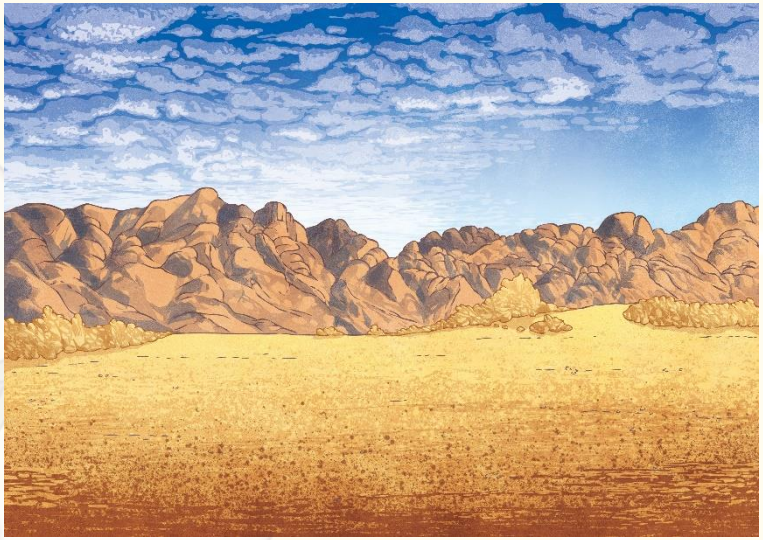

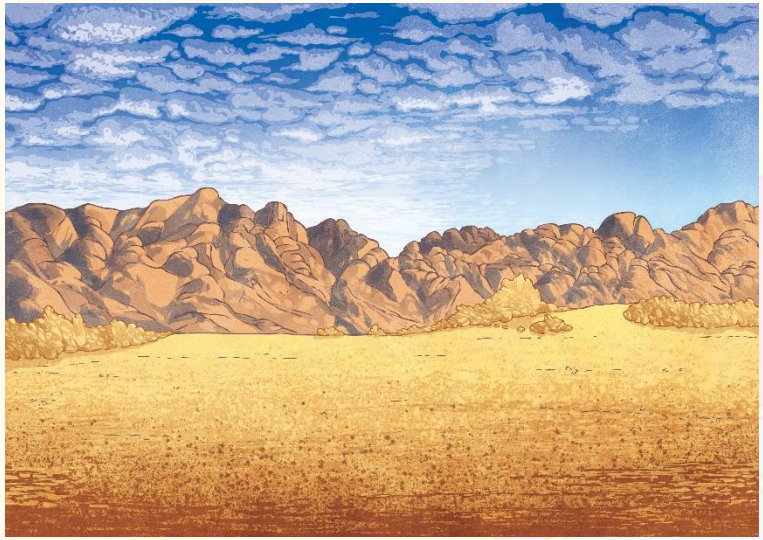

twinkl.com

What Is Half of 4?

Answer is……

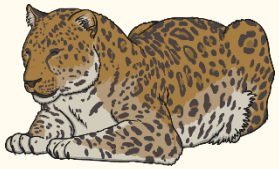
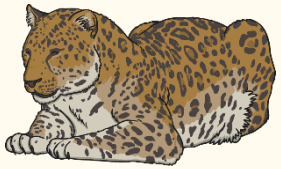
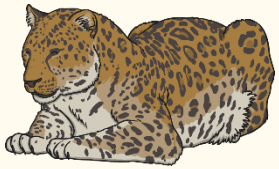
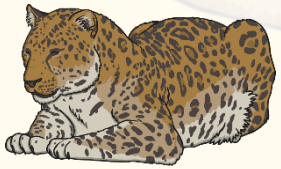

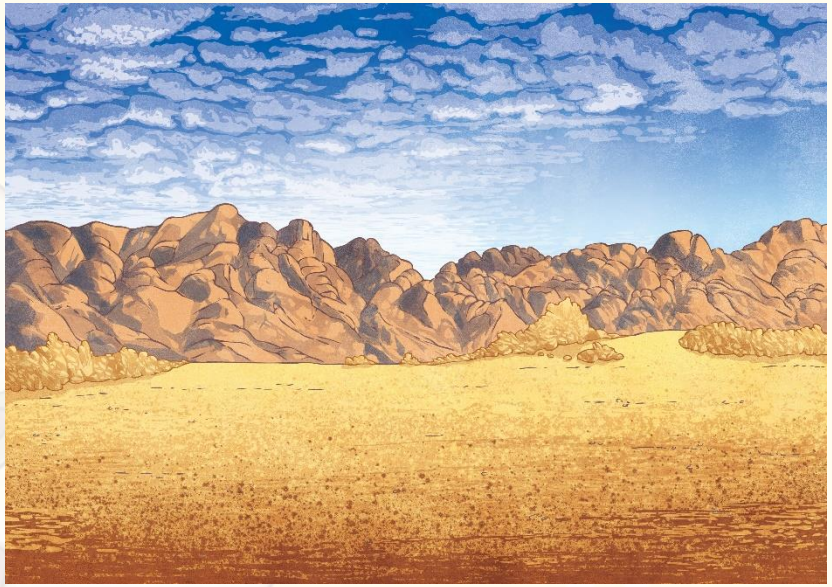
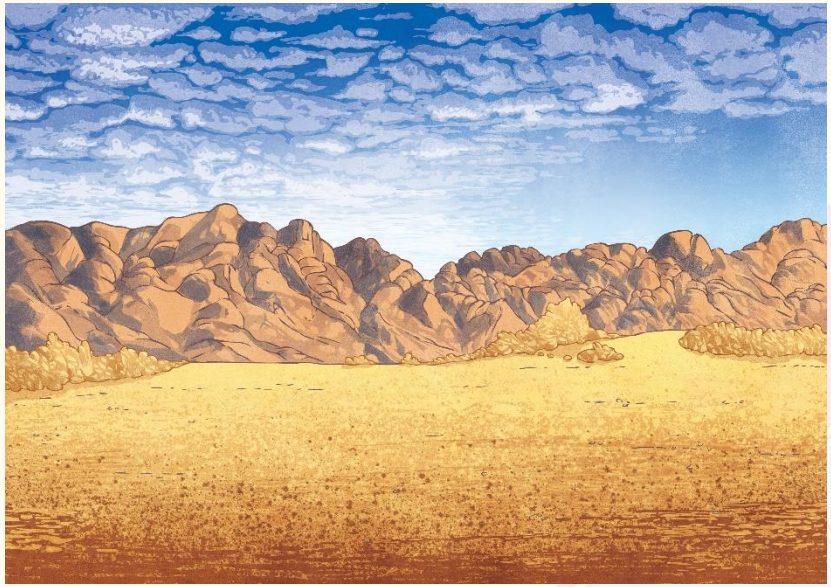

twinkl.com

Can You Share the 6 Falcons Equally between the 2 Branches?

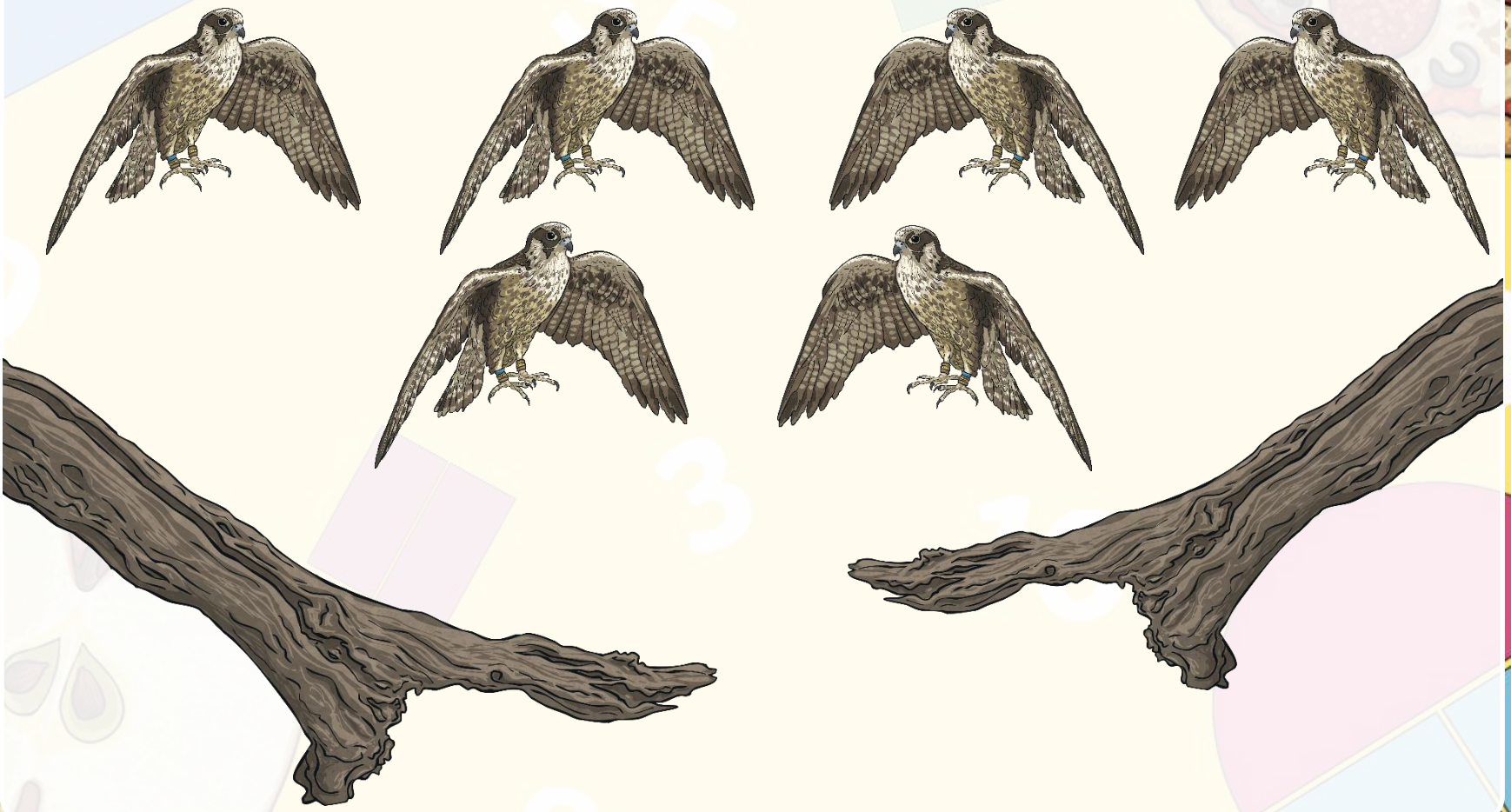

twinkl.com

What Is Half of 6?

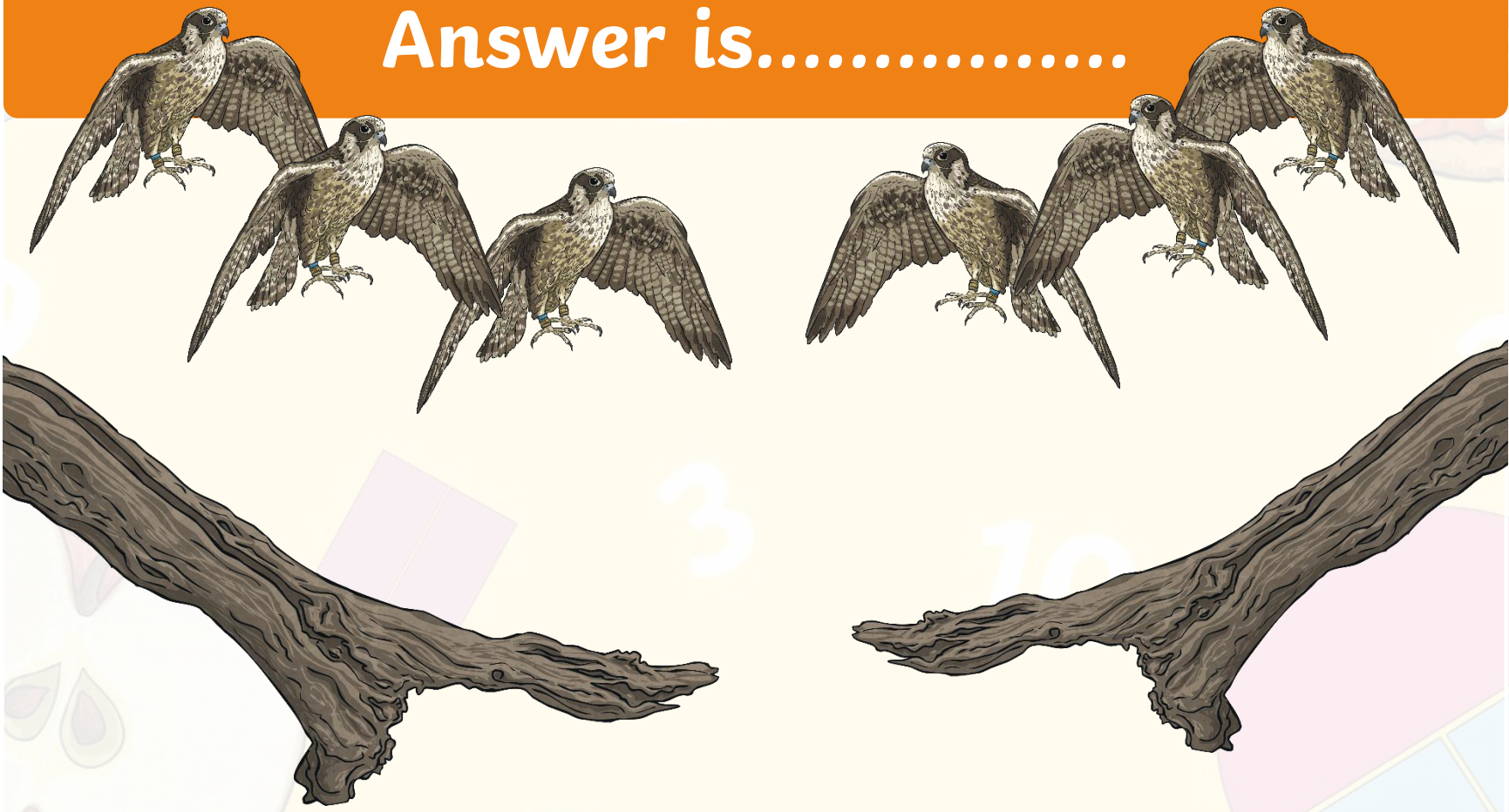

Answer is.....

twinkl.com

Can You Share the 10 Gazelle Equally between the 2 Hills?

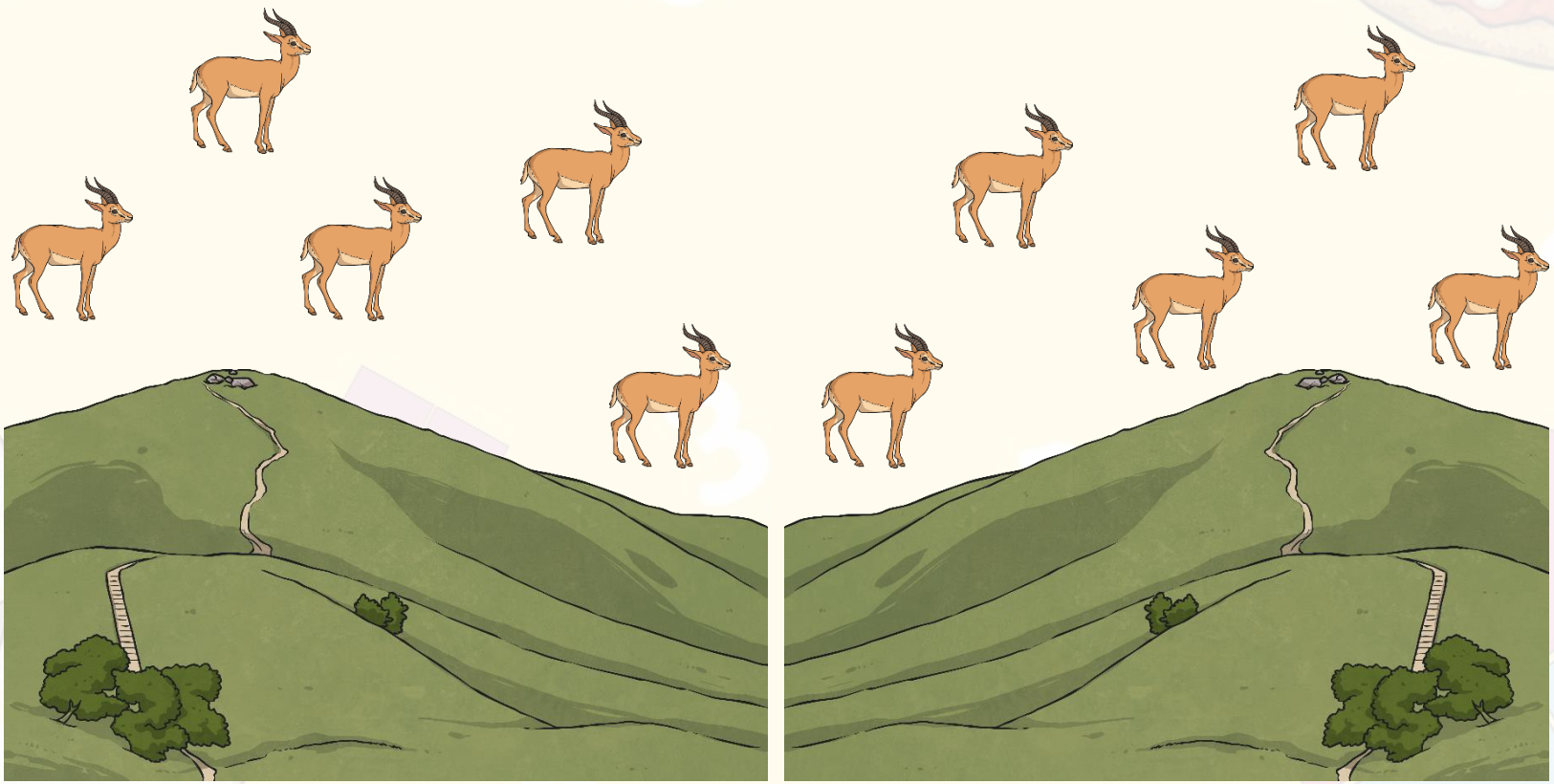

twinkl.com

What Is Half of 10?

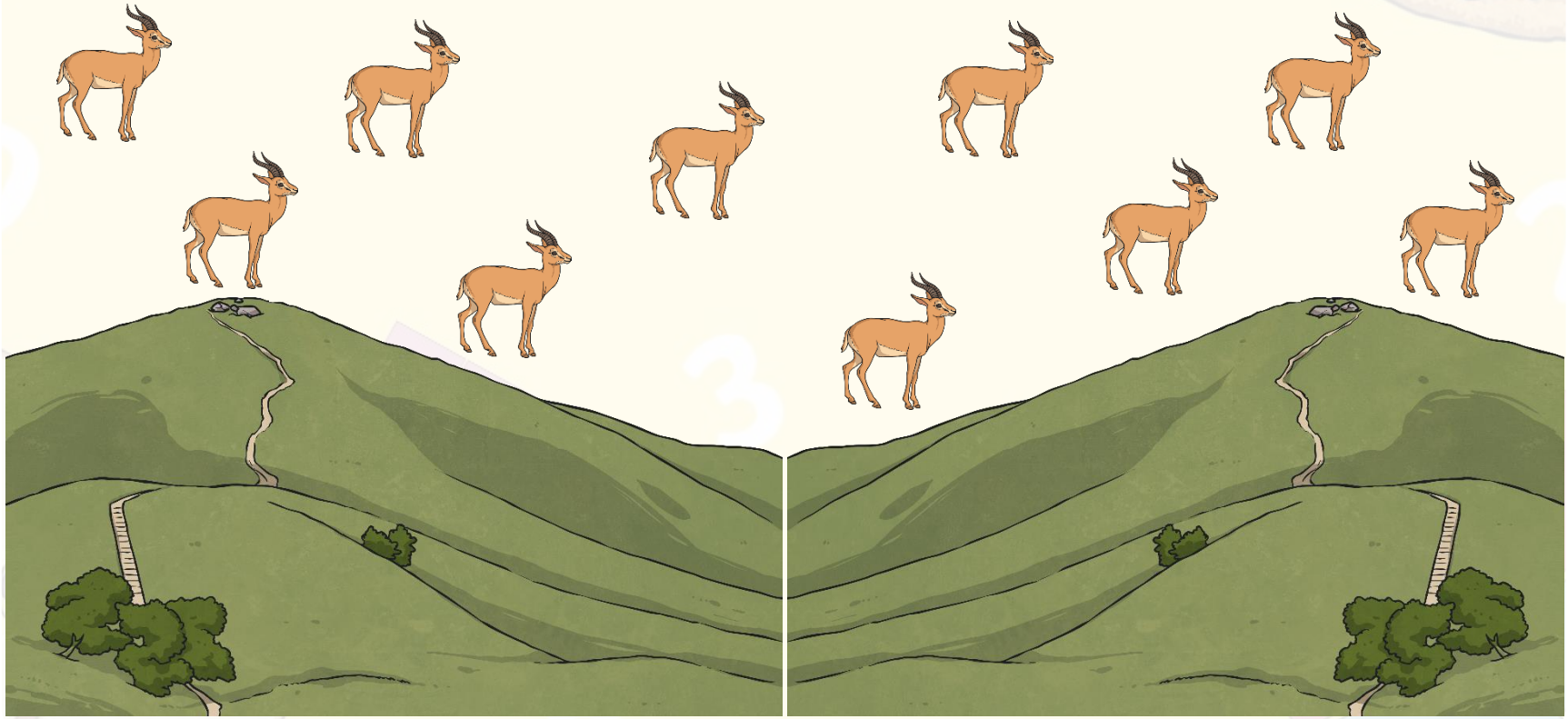

Answer is .....

twinkl.com

Useful Strategies

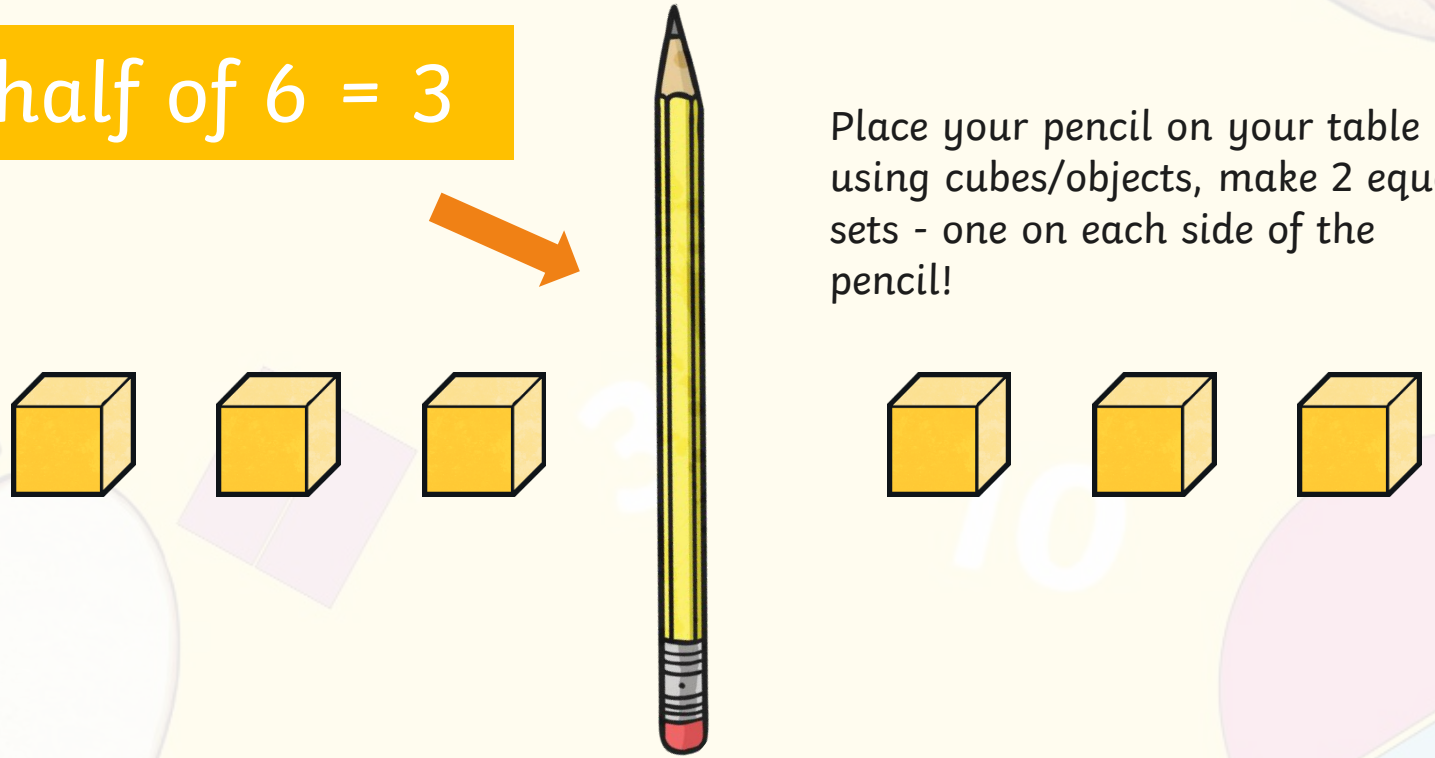

Finding Half of **6**

half of 6 = 3

Place your pencil on your table and using cubes/objects, make 2 equal sets - one on each side of the pencil!

twinkl.com

Share the cubes

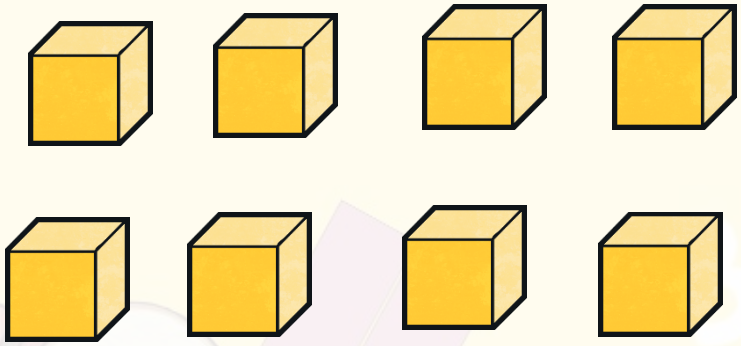

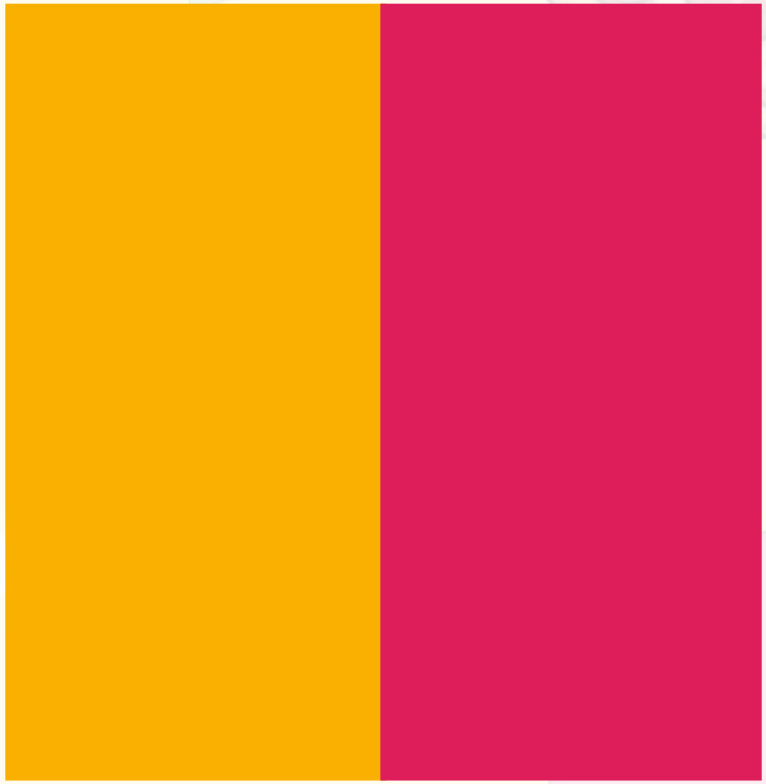

What is half of 8?

Answer is....

twinkl.com

Share the cubes

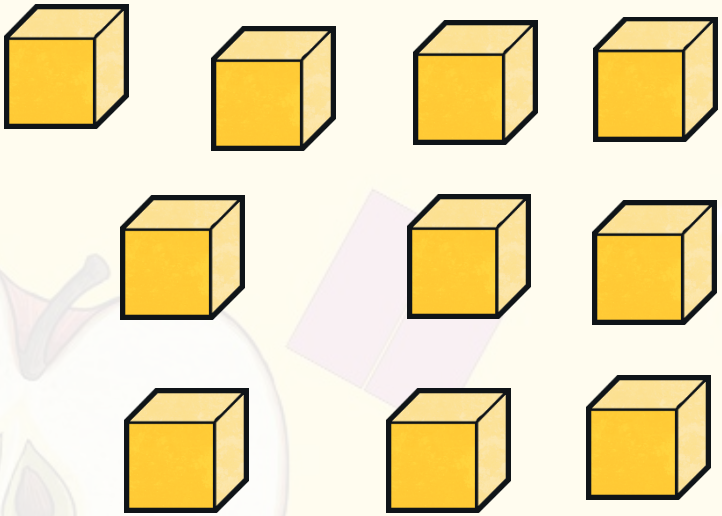

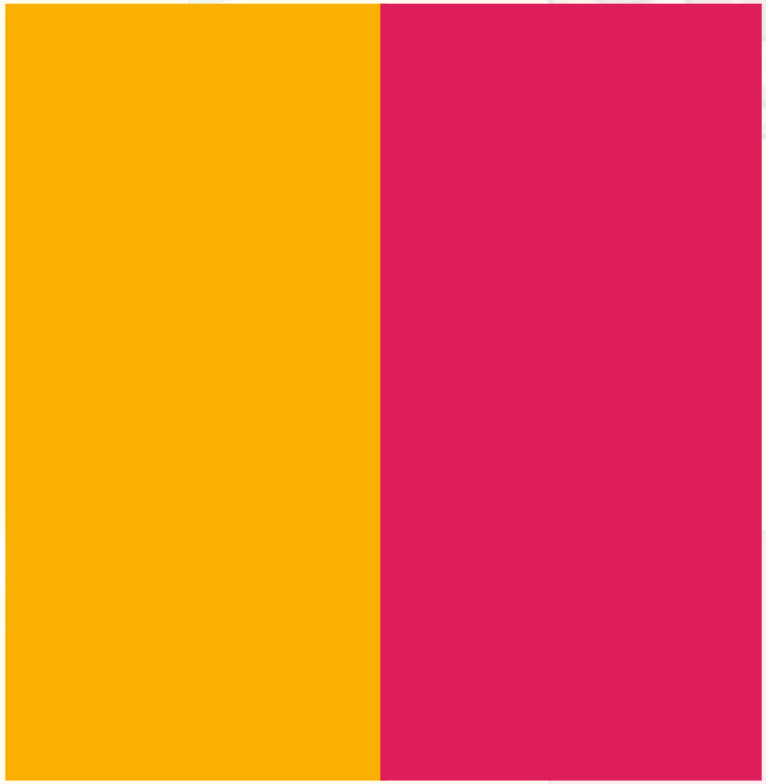

What is half of 10?

Answer is.....

twinkl.com

What is half of 12?

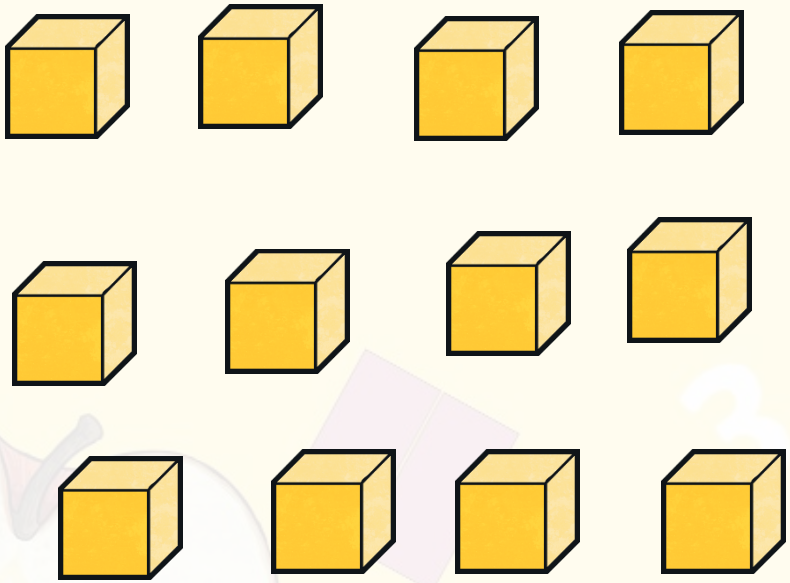

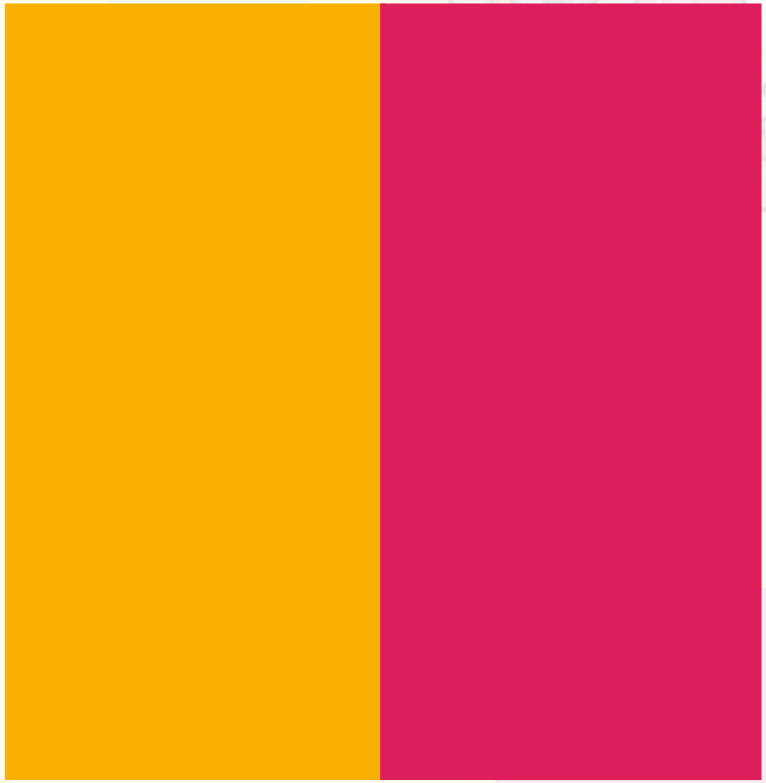

Share the cubes into the coloured zones.

Answer 25

twinkl.com

What is half of 20?

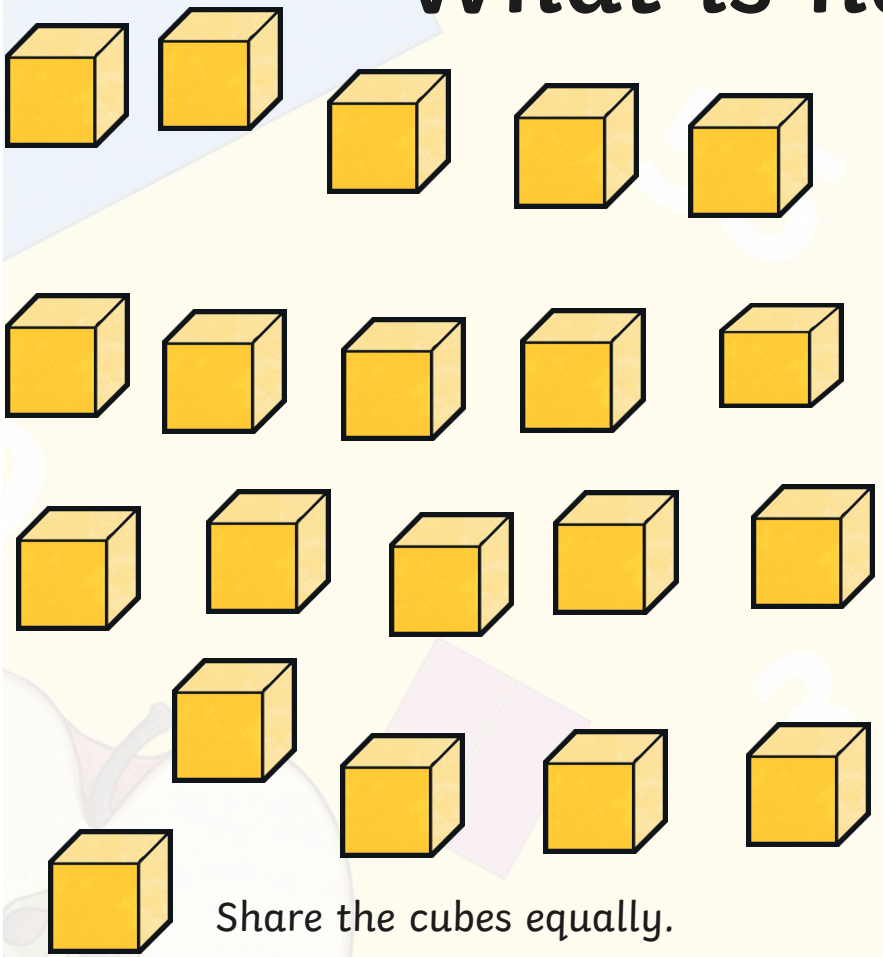

Share the cubes equally.

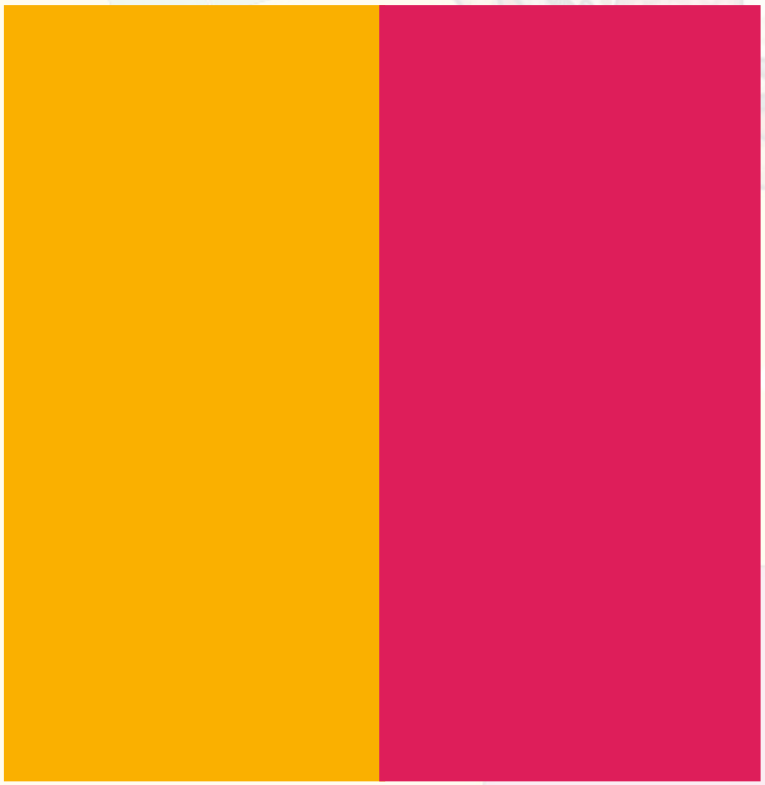

Answer is .....

twinkl.com

Problem Solving

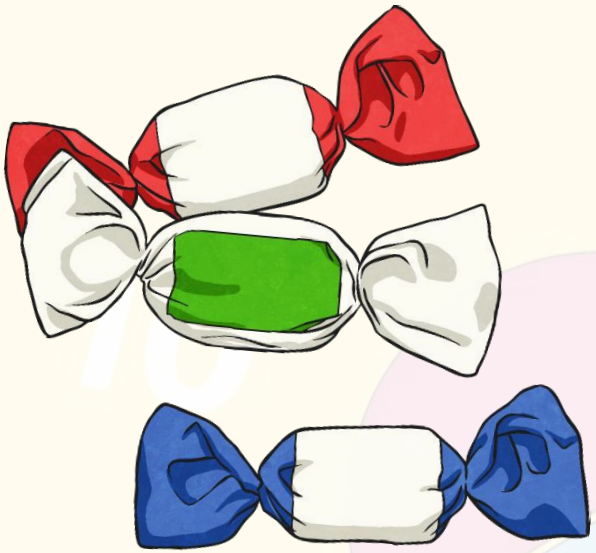

Anna had 10 sweets.
She gave half to Max.

How many is half? What should you do first? Remember Anna and Max need to have the same so it is fair and equal.

twinkl.com

Problem Solving

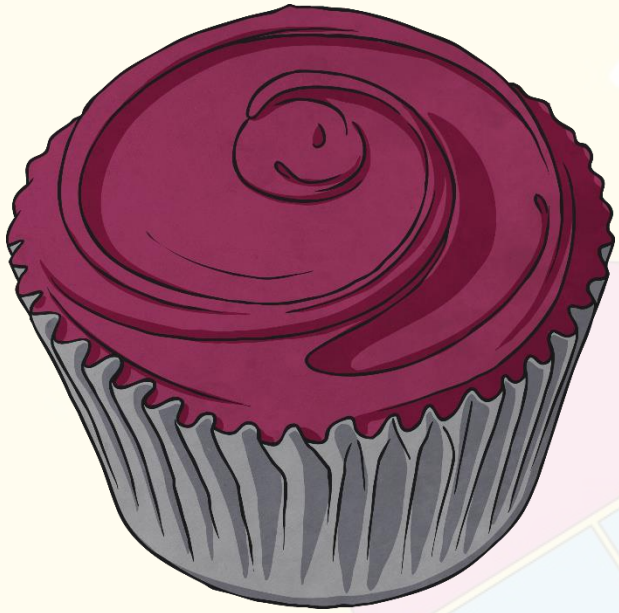

Miss Smith made 8 cakes. She shared them equally between 2 children.

How many cakes did the children each get?

Use objects to help work out the problem practically

Problem Solving

Adam had 10 stickers.
He gave half to his friend, Sam.

How many did he give to Sam?

Who had the most stickers or did they have the same amount?

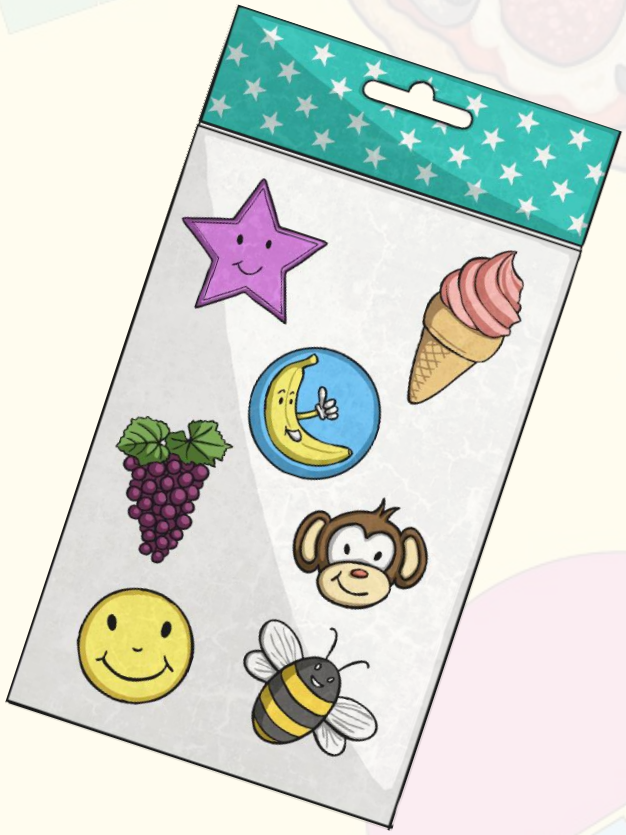

twinkl.com

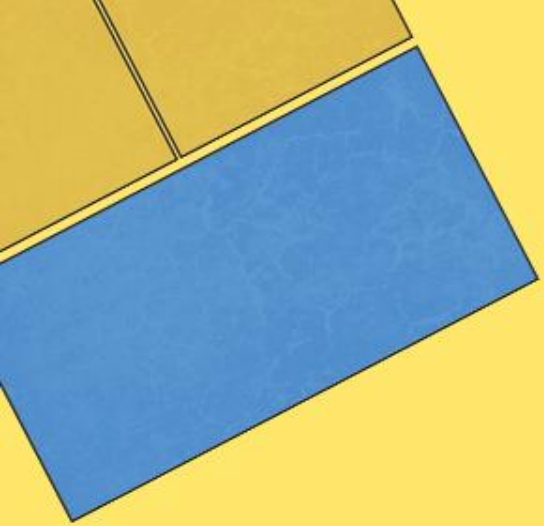

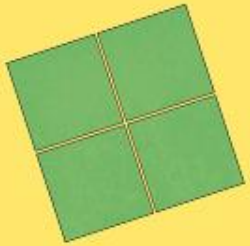

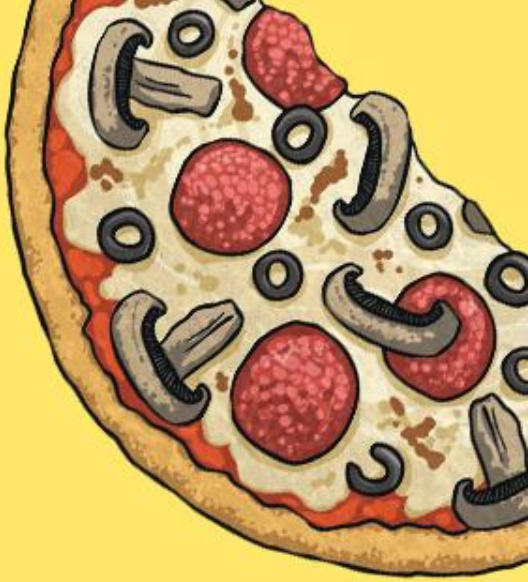

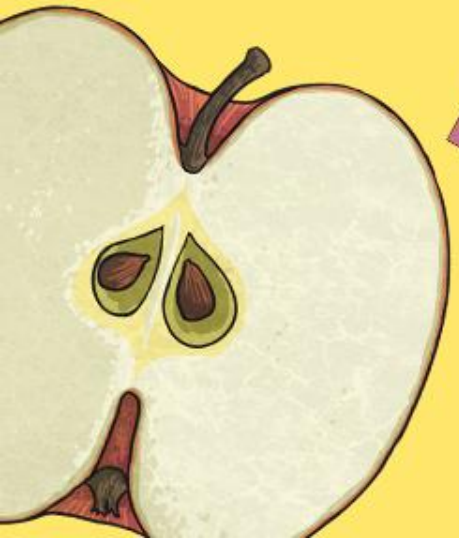

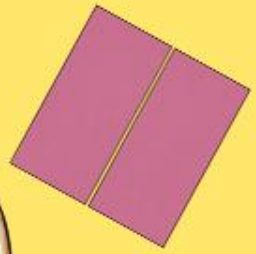

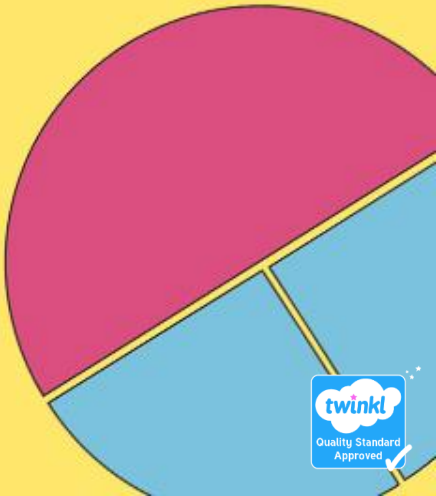

twinkl

twinkl Quality Standard Approved